Topographic maps

11 Questions

NAME : _____

CLASS : _____

DATE : _____

1. 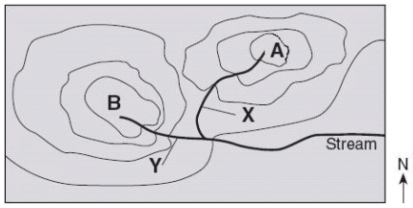

Which direction is the stream flowing?

- a) northward
- b) southward
- c) westward
- d) eastward

2. 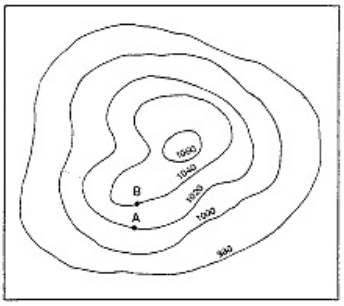

Figure E-1: Isolated Hill

What is the highest elevation this hill could possibly have? (might not be labeled)

- a) 1040
- b) 1060
- c) 1079
- d) 1009

Help

3.

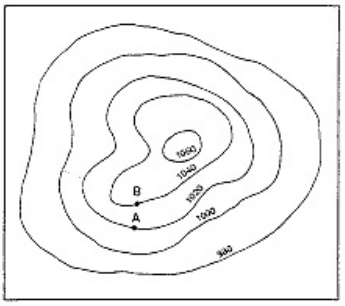

Figure E-1: Isolated Hill

What is the contour interval on this map?

- a) 100
- b) 10
- c) 15
- d) 20

4.

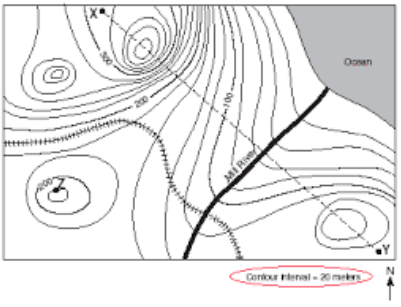

How many peaks are on the map? (hill tops)

- a) 4
- b) 3
- c) 2
- d) 1

5. It is steep on a topographic map where _____.

- a) lines are closest together
- b) a river flows into a lake
- c) contours bend
- d) contours are far apart

6.

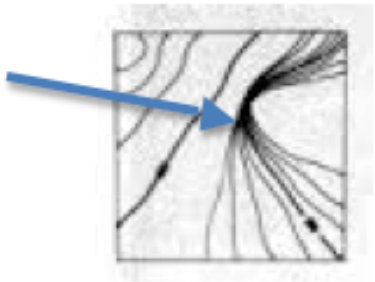

What feature is at the arrow?

- a) volcano
- b) mountain
- c) cliff
- d) river

7.

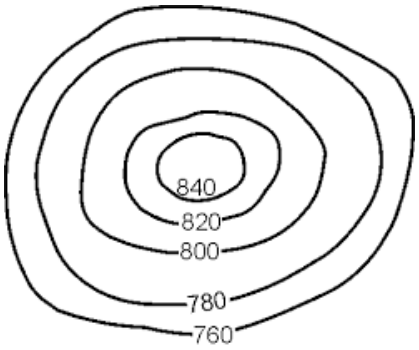

Determine the contour interval:

- a) 5 m
- b) 10 m
- c) 15 m
- d) 20 m

8.

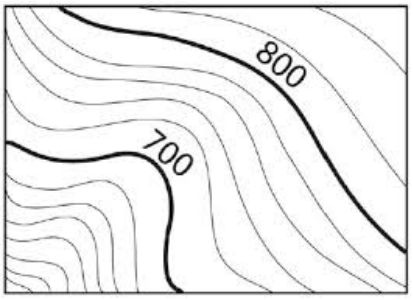

What are the darker lines called?

- a) roads
- b) index contour
- c) contour interval
- d) waves

9. 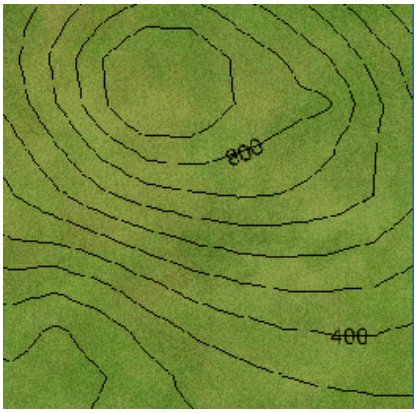

What is the contour interval of the topographic map below?

- a) 400 m
- b) 200 m
- c) 100 m
- d) 80 m

10. What do contour lines that are farther apart represent?

- a) waterfall
- b) steep area
- c) gentle slope
- d) river

11. 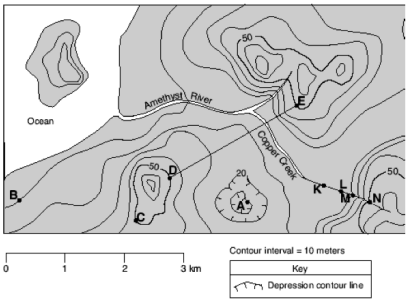

If we were in a plane, Path B --> C is about the same distance as path E --> N. But, which path is the easier walk?

- a) B --> C is the easier walk
- b) E --> N is the easier walk
- c) B --> C and E --> N are the same walking distance

Answer Key

1. d
2. c
3. d
4. a
5. a
6. c
7. d
8. b
9. d
10. c
11. a